Domino Number Bonds

Name: _____ Date: _____

Instructions: Count the dots on each side of the domino. Write the number bond equation.

●●● | ●●●●

_____ + _____ = _____

●● | ●●●●●

_____ + _____ = _____

● | ●●●●●●

_____ + _____ = _____

●●●●● | ●●

_____ + _____ = _____

●●●● | ●●●●

_____ + _____ = _____

●●● | ●●●

_____ + _____ = _____

Challenge! 🌟

Draw your own domino and write the number bond:

_____ + _____ = _____